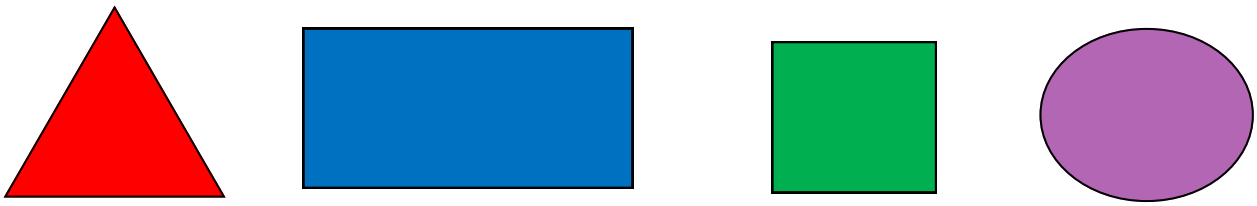

Can you name these 2D objects?

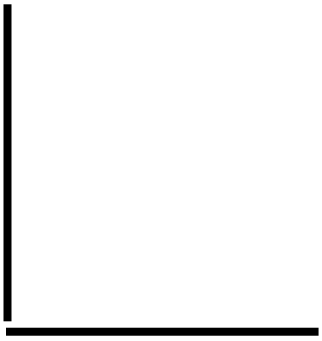

Here is part of a 2D shape. How many different ways can you complete the shape using one or more straight lines. Draw the shapes.

Choose a 3D object you find at home. Use one of the faces as a stencil to draw around. Name the shape that you have drawn. How many different 2D shapes can you draw using 3D shapes in your home.

Please note: It is important to see a 2D shape is flat.

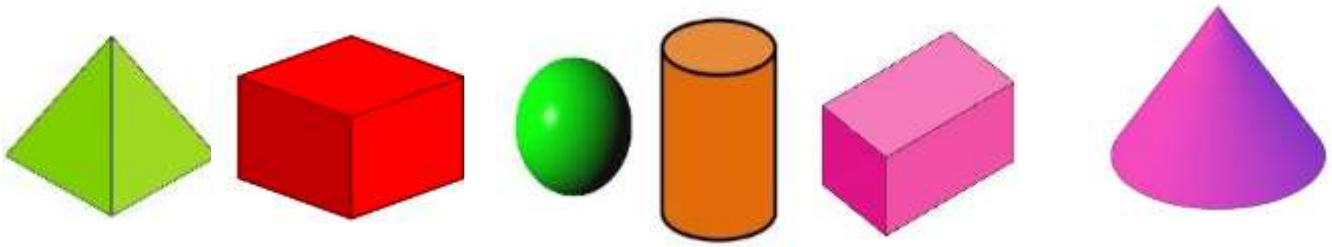

Can you draw a line from the 3D shape to the correct name?

cube cylinder cuboid pyramid cone sphere

Go on a 3D shape hunt around your home and make a list of what you find.

Shape	Object
Tin of beans	Cylinder